पुणा International School

Shree Swaminarayan Gurukul, Zundal

NAME……. GRADE JR.KG SUBJECT MATHS

Q.1

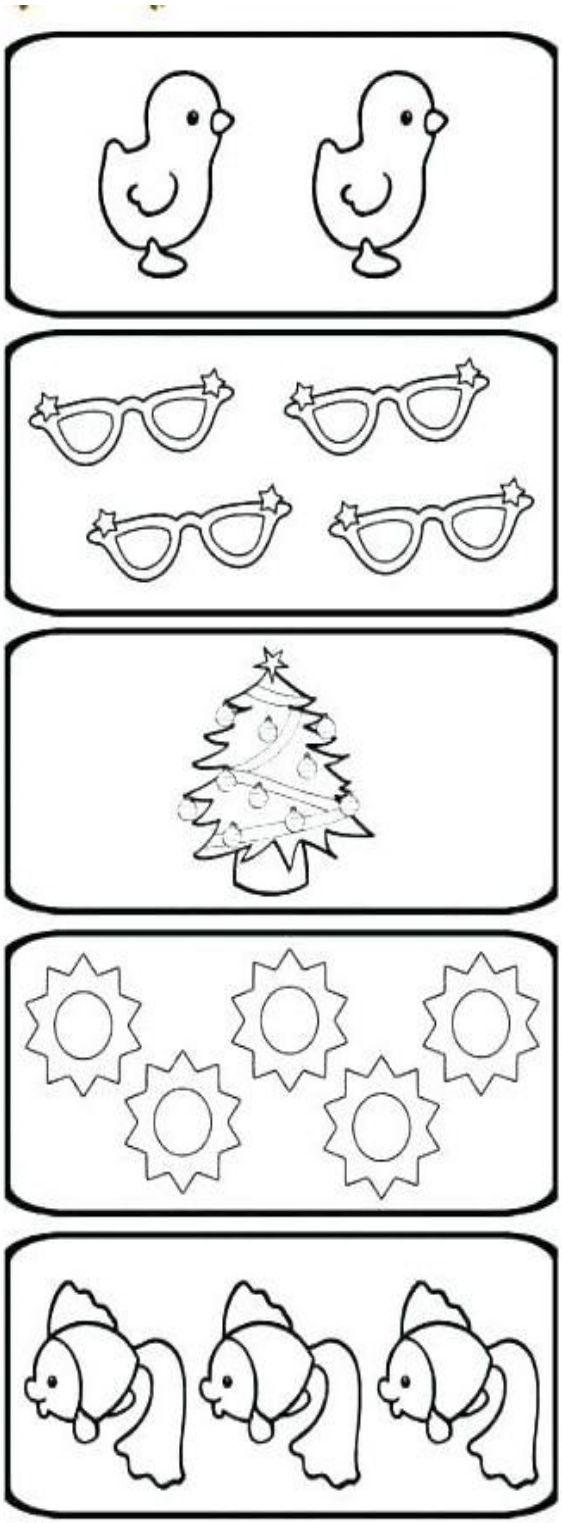

. COUNT THE PICTURE AND CIRCLE THE NUMBER.

1 3 2

5 4 2

4 2 1

3 5 4

2 1 3

Q.2.MATCH THE FOLLOWING NUMBERS WITH THE CORRECT PICTURES

6	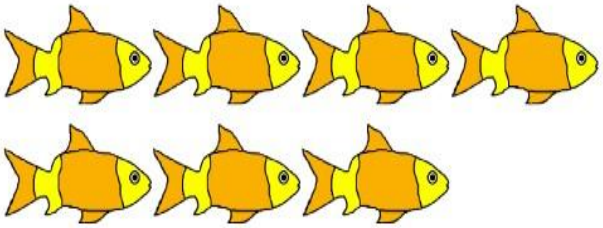
7	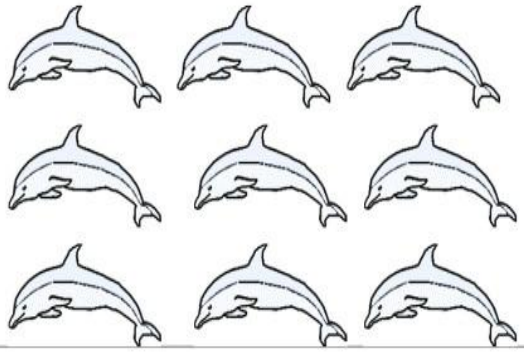
8	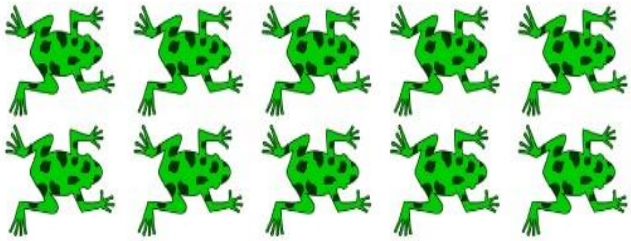
9	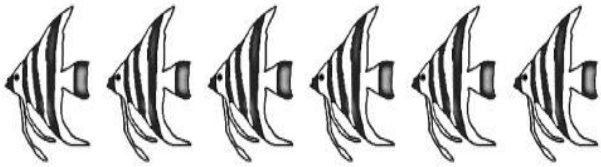
10	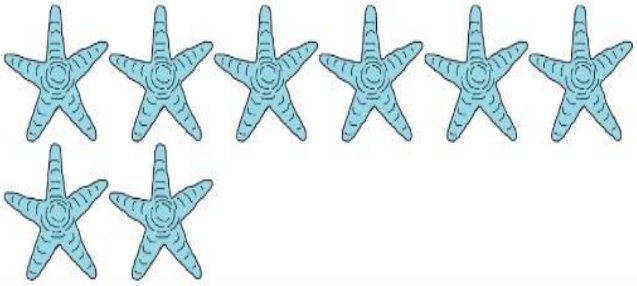

Q.3

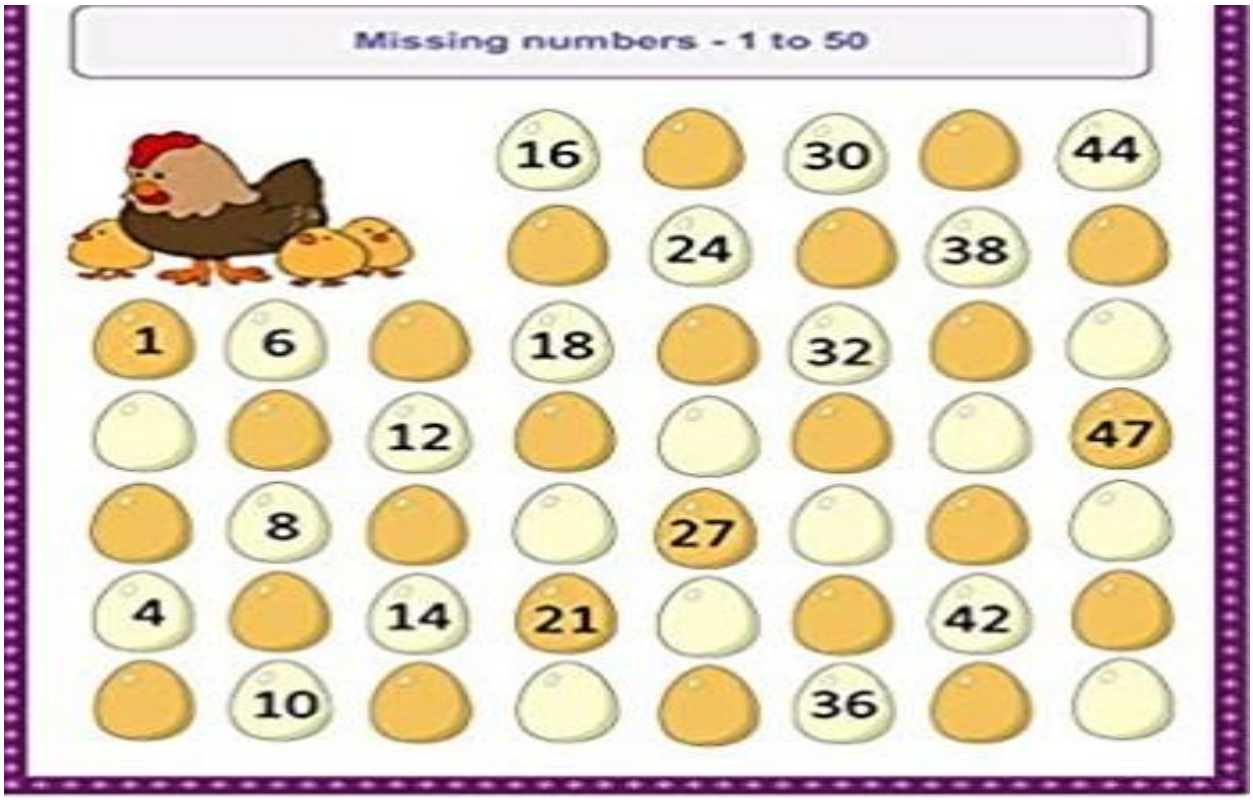

.WRITE THE MISSING NUMBER INSIDE THE EGG.